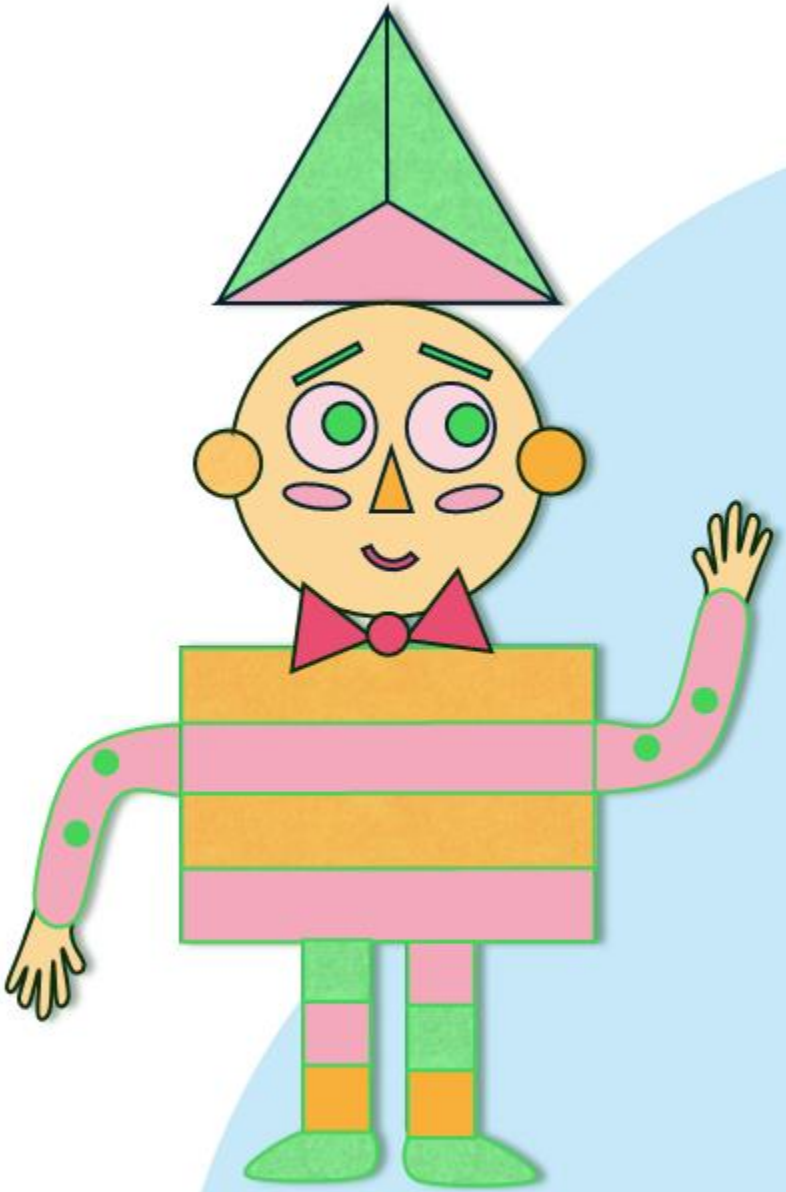

Let's count shapes!

Shape recognition and counting worksheets.

Perky Learning all rights reserved

Name: _____

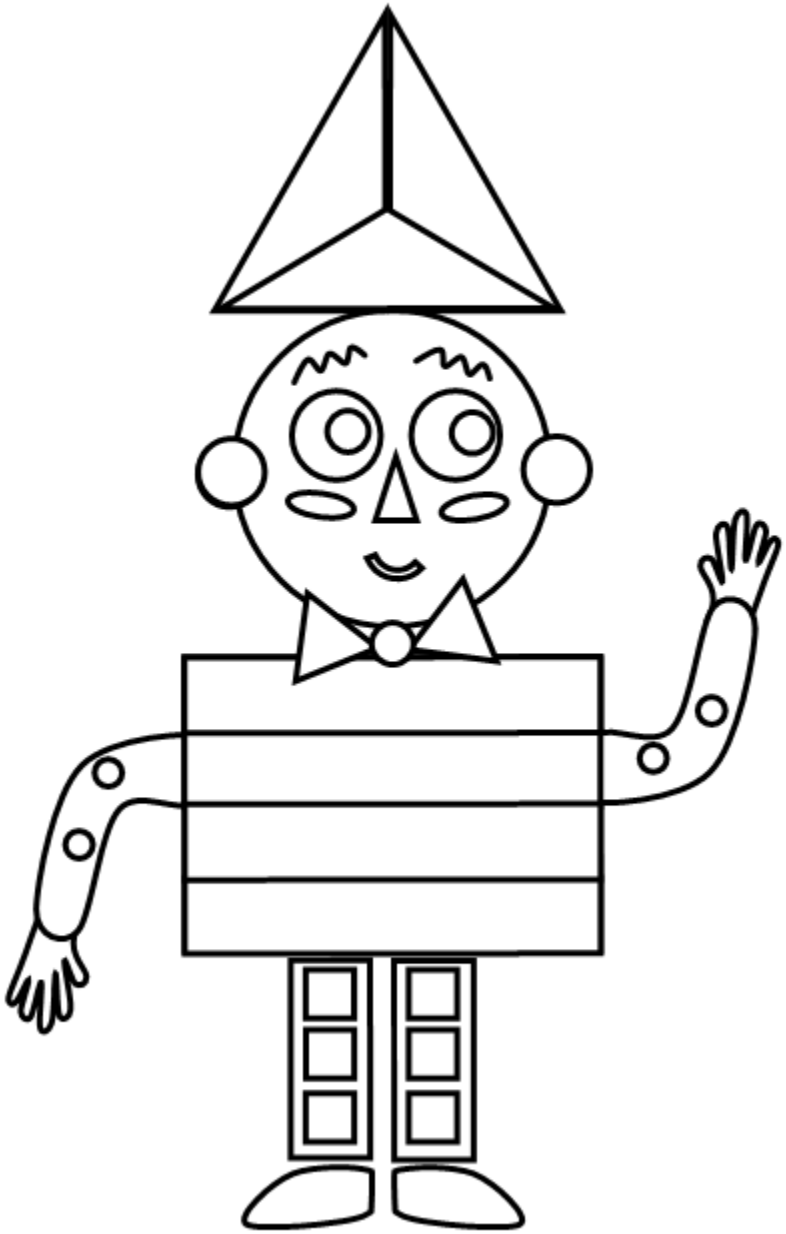

Let's count shapes

Have a look at the image.
Read the questions and circle the right answers. Then color the shapes.

How many triangles are in the image?

4 5 7 6

How many circles are in the image?

9 11 12 10

How many squares are in the image?

7 6 4 5

How many ovals are in the image?

4 1 2 3

How many rectangles are in the image?

7 8 6 4

Perky Learning all rights reserved

Name: _____

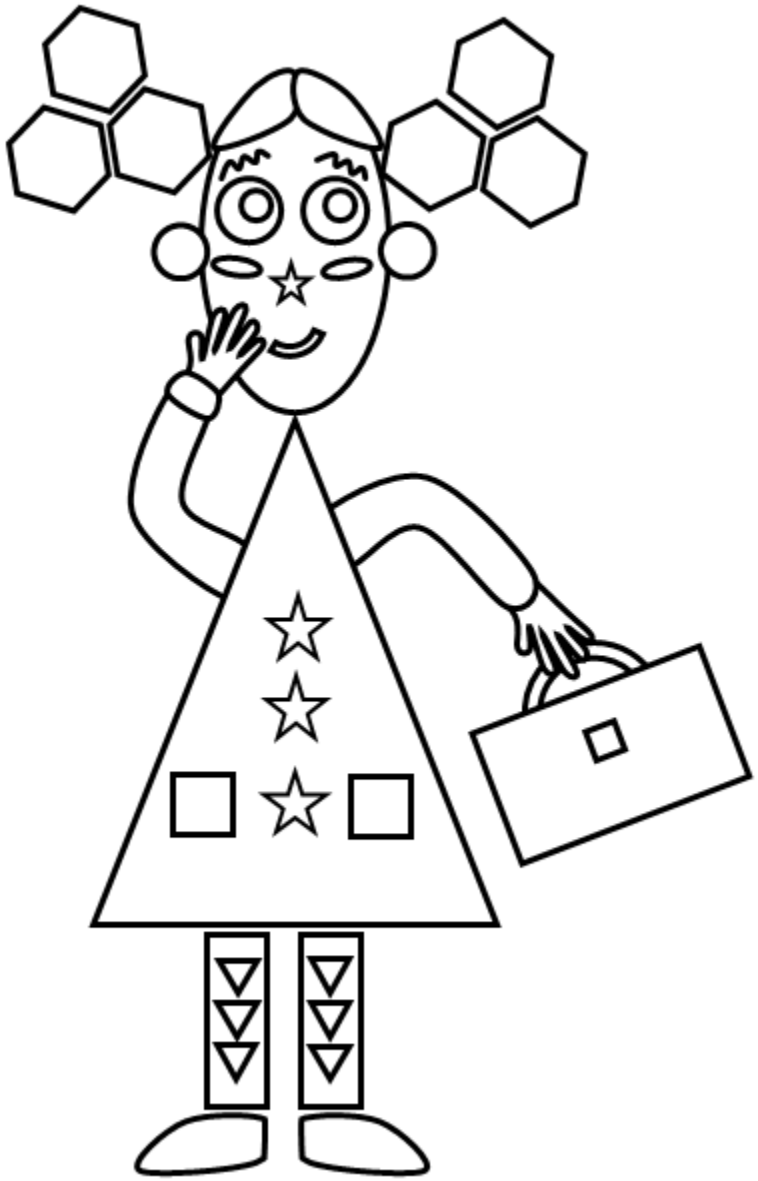

Let's count shapes

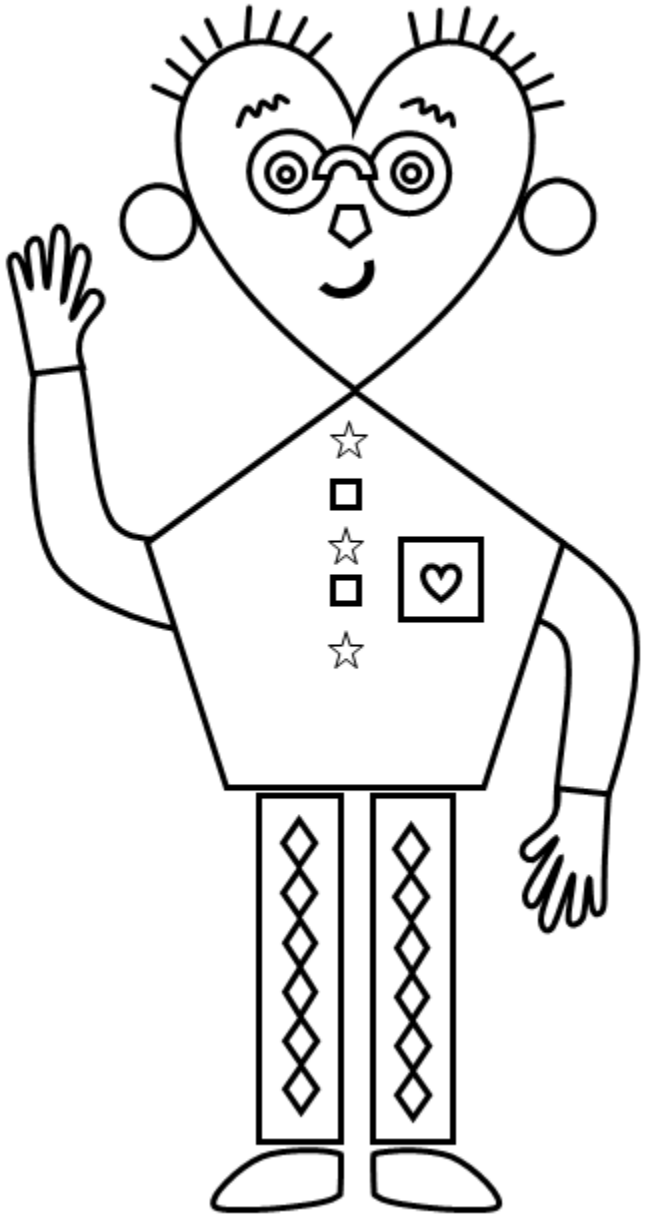

Have a look at the image.
Read the questions and circle the right answers. Then color the shapes.

How many ovals are in the image?

3 2 1 4

How many circles are in the image?

4 7 5 6

How many triangles are in the image?

6 5 7 8

How many stars are in the image?

4 3 6 2

How many rectangles are in the image?

4 7 6 3

How many squares are in the image?

8 3 1 2

How many hexagons are in the image?

9 7 6 5

Perky Learning all rights reserved

Name: _____

Let's count shapes

Have a look at the image.
Read the questions and circle the right answers. Then color the shapes.

How many hearts are in the image?

1 2 4 3

How many circles are in the image?

6 7 8 4

How many squares are in the image?

3 2 4 1

How many diamonds are in the image?

10 11 12 13

How many rectangles are in the image?

4 1 3 2

How many pentagons are in the image?

4 2 5 1

How many stars are in the image?

5 2 3 4

Perky Learning all rights reserved

Name: _____

Let's count shapes

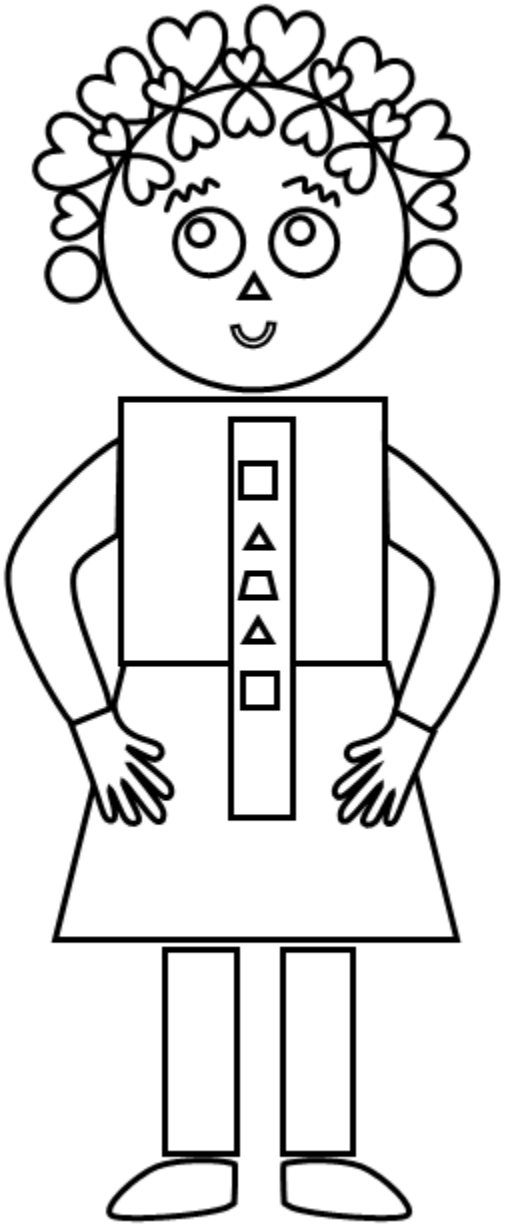

Have a look at the image.
Read the questions and circle the right answers. Then color the shapes.

How many hearts are in the image?

16 17 18 15

How many circles are in the image?

5 6 4 7

How many triangles are in the image?

4 3 2 5

How many trapeziums are in the image?

5 2 4 3

How many rectangles are in the image?

3 4 5 2

How many squares are in the image?

1 2 3 4

Perky Learning all rights reserved

Answer sheet

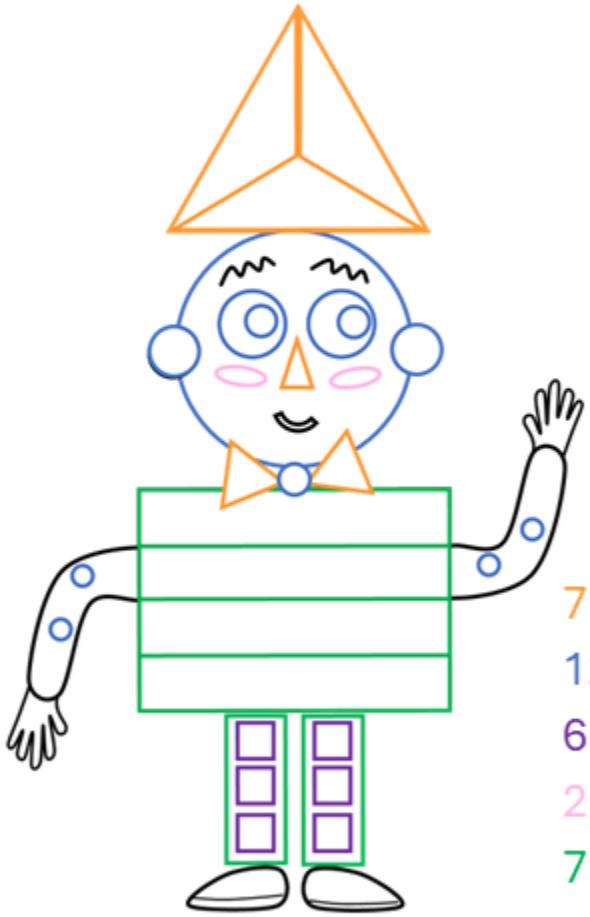

7 triangles
12 circles
6 squares
2 ovals
7 rectangles

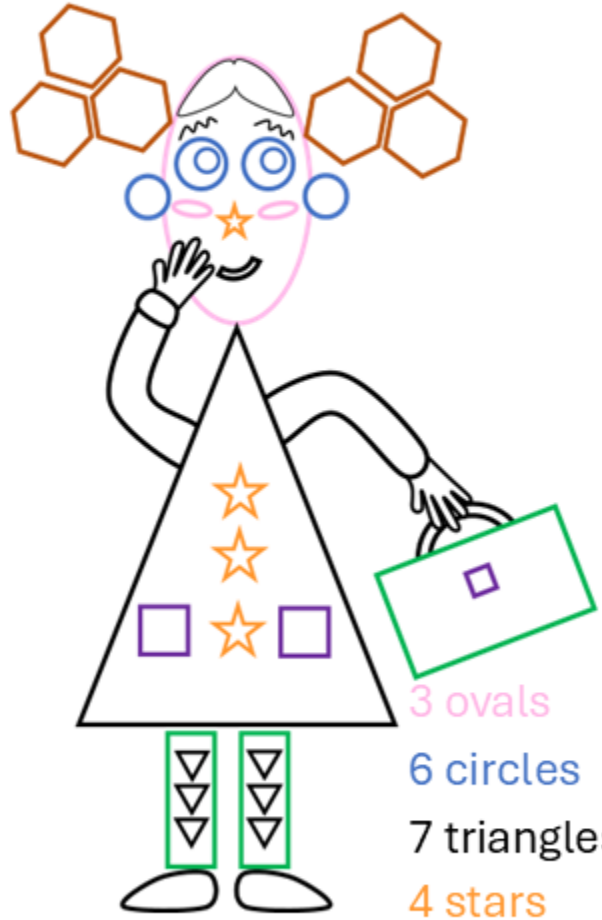

3 ovals
6 circles
7 triangles
4 stars
3 rectangles
3 squares
6 hexagons

Perky Learning all rights reserved

Answer sheet

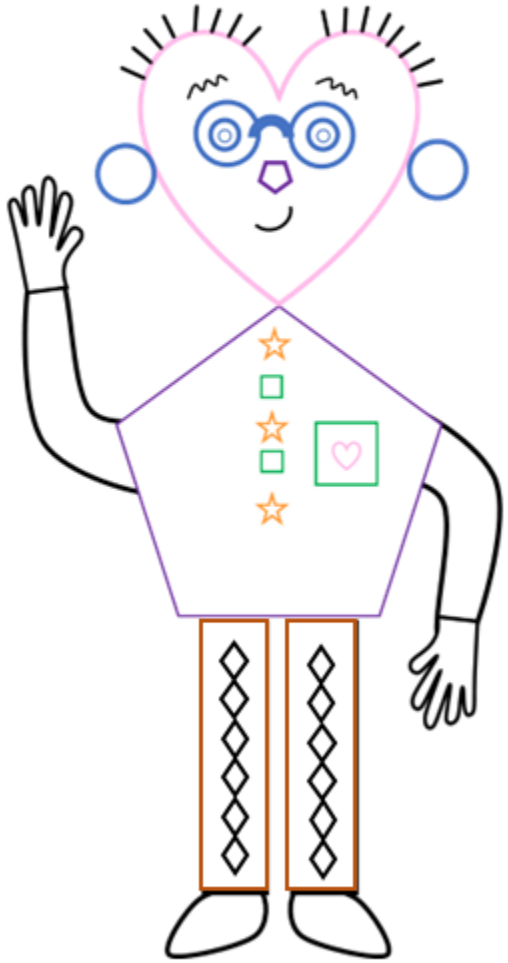

2 hearts
8 circles
3 squares
12 diamonds
2 pentagons
2 rectangles
3 stars

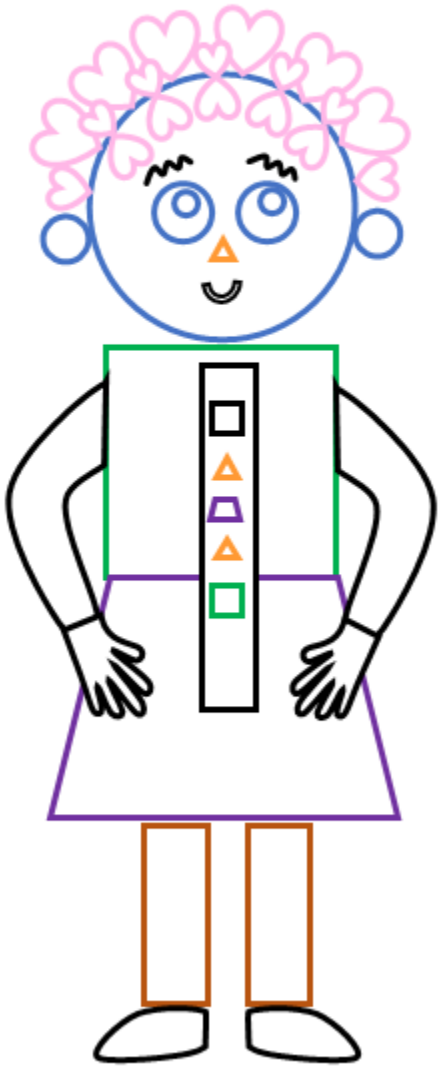

18 hearts
7 circles
3 triangles
2 trapeziums
3 rectangles
3 squares

Perky Learning all rights reserved